Trigonometry Worksheet T4 – Calculating Angles

Work out the angles labelled. Question 1 requires Sine, question 2 requires Cosine, and question 3 requires Tangent. The rest .... you will need to work out which to use!

1.

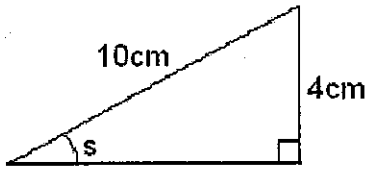

2.

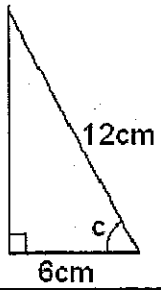

3.

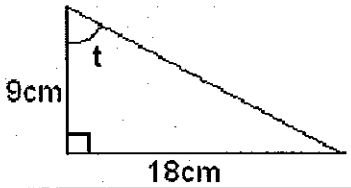

4.

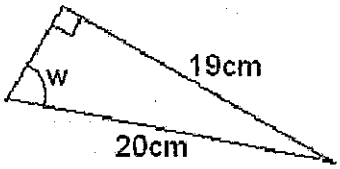

5.

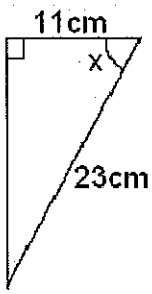

6.

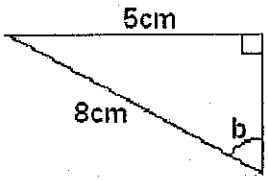

7.

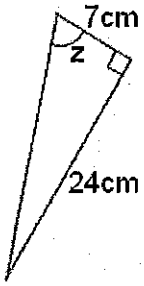

8.

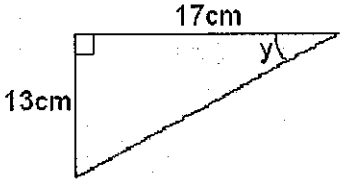

9.

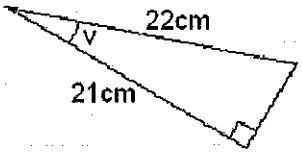

10.

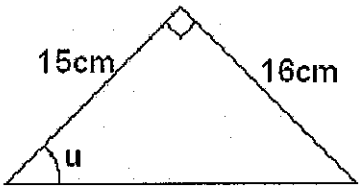

Trigonometry Worksheet T4 – Calculating Angles

Work out the angles labelled. Question 1 requires Sine, question 2 requires Cosine, and question 3 requires Tangent. The rest .... you will need to work out which to use!

1.

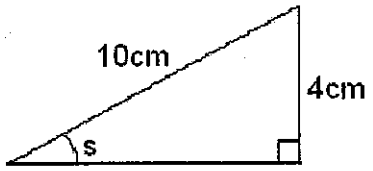

2.

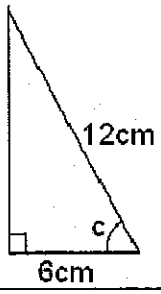

3.

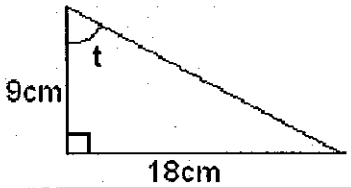

4.

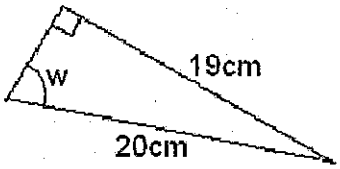

5.

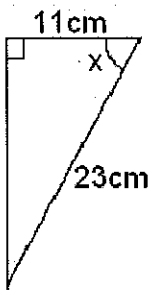

6.

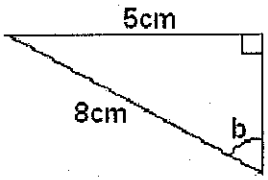

7.

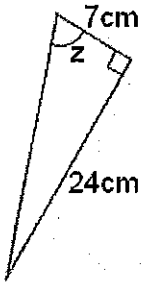

8.

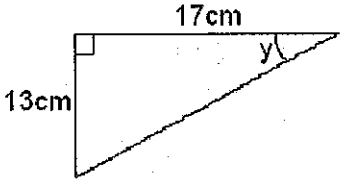

9.

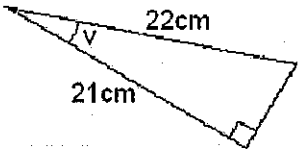

10.

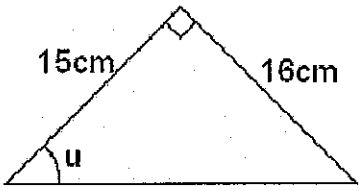